Name _____ Date _____

Circle the stick that is shorter than the other.

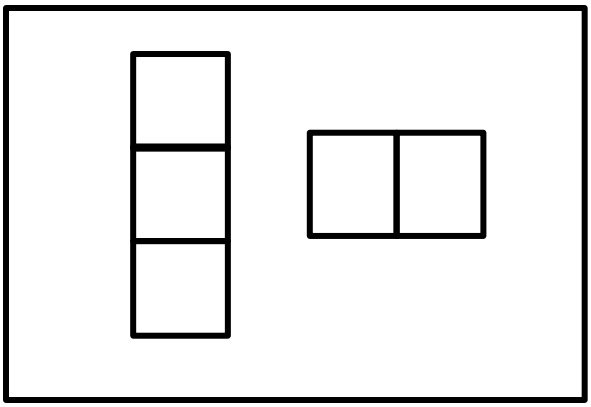

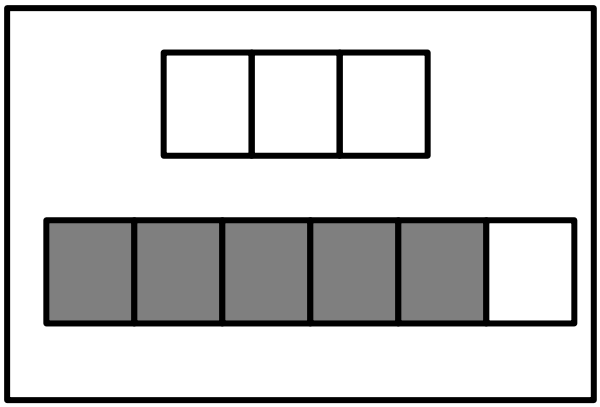

Circle the stick that is longer than the other.

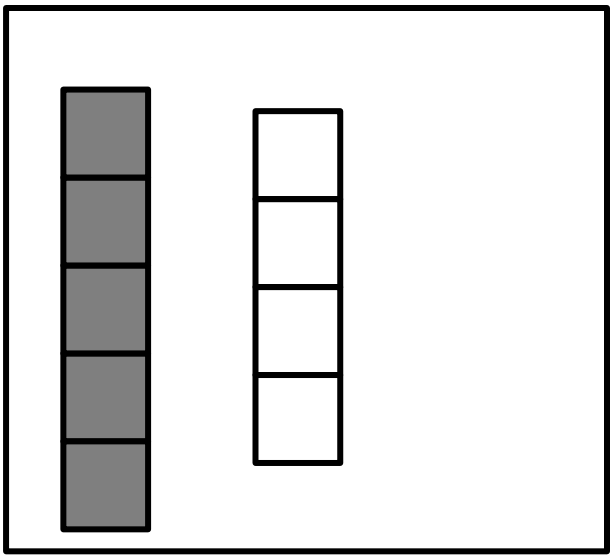

My _____ -stick is longer than my _____ -stick.

My _____ -stick is shorter than my _____ -stick.

This work is licensed under a Creative Commons Attribution-NonCommercial-ShareAlike 3.0 Unported License

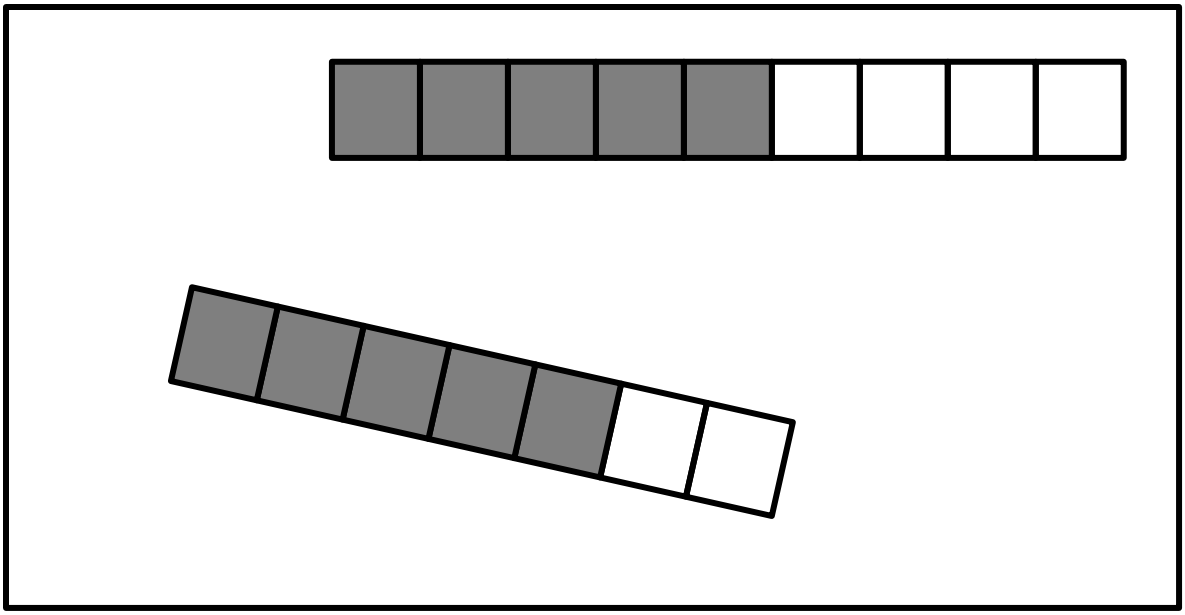

Circle the stick that is shorter than the other stick.

My _____ -stick is longer than my _____ -stick.

My _____ -stick is shorter than my _____ -stick.

On another paper, draw a 6-stick.

Draw a stick longer than your 6-stick.

Draw a stick shorter than your 6-stick.

OR

On another paper, draw a 9-stick.

Draw a stick longer than your 9-stick.

Draw a stick shorter than your 9-stick.

This work is licensed under a Creative Commons Attribution-NonCommercial-ShareAlike 3.0 Unported.License

Name _____ Date _____

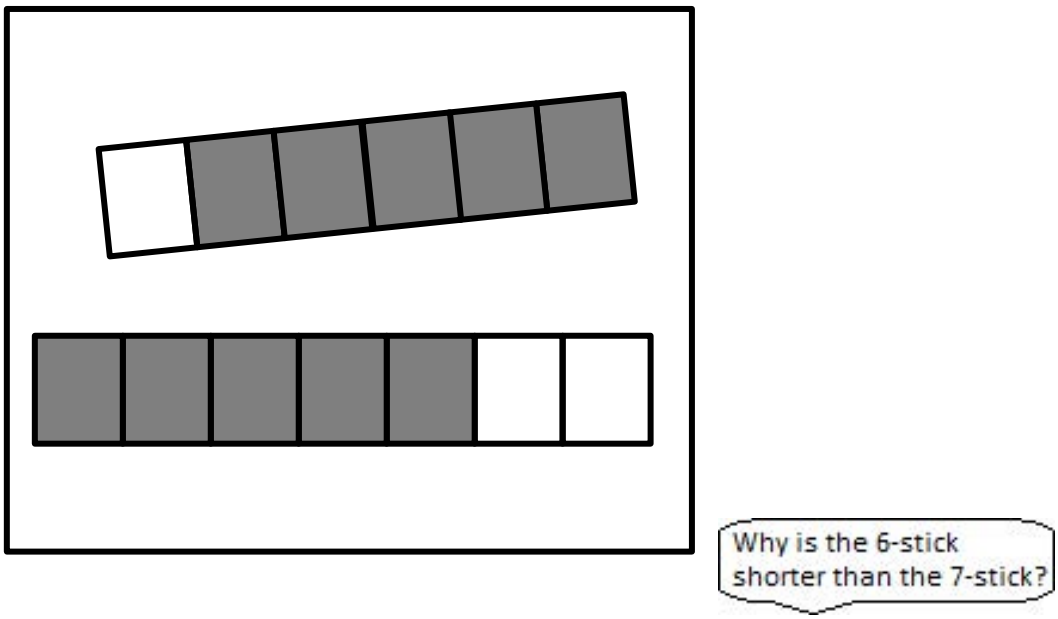

Circle the stick that is shorter than the other.

My 6 -stick is shorter than my 7 -stick.

My _____ -stick is longer than my _____ -stick.

On another paper, draw a 7-stick.

Draw a stick that is longer than the 7-stick.

Draw a stick that is shorter than the 7-stick.

BY-NC-SA This work is licensed under a Creative Commons Attribution-NonCommercial-ShareAlike 3.0 Unported License

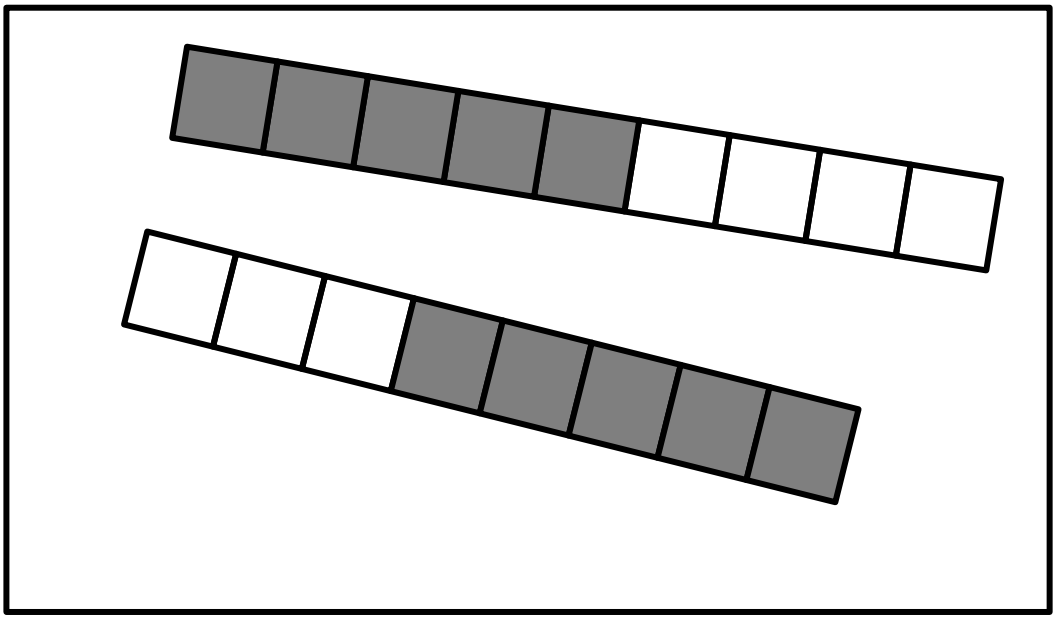

Circle the stick that is longer than the other.

My _____ -stick is shorter than my _____ -stick.

My _____ -stick is longer than my _____ -stick.

On another paper, draw a stick that is between a 4- and a 6-stick.

Draw a stick that is longer than your new stick.

Draw a stick this is shorter than your new stick.

This work is licensed under a Creative Commons Attribution-NonCommercial-ShareAlike 3.0 Unported License